Maths-Whizz Teachers' Resource

Name: . . . . . Class: . . . . . .

Solving Problems

Draw a line to link each box on the left to its algebraic expression.

Q1

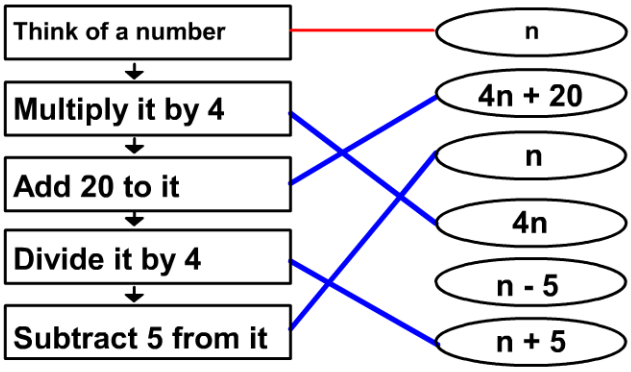

Q2

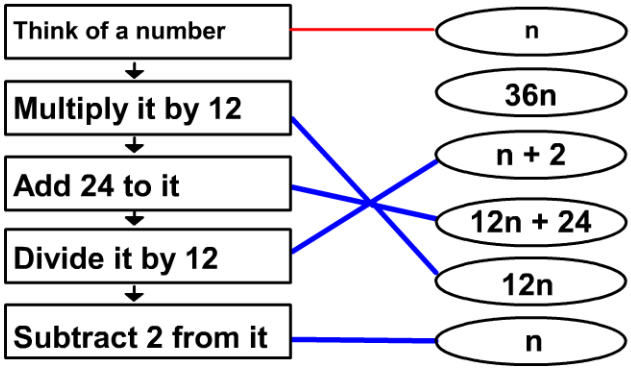

Q3

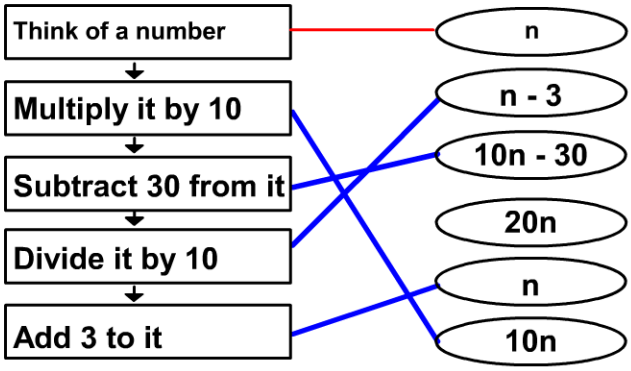

Maths-Whizz Teachers' Resource

Name: . . . . . Class: . . . . . .

Solving Problems

Draw a line to link each box on the left to its algebraic expression.

Q4

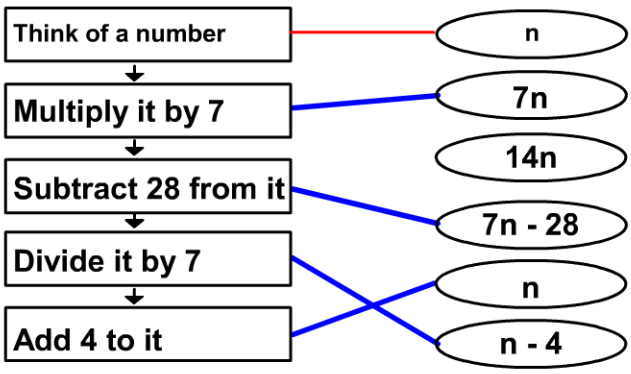

Q5

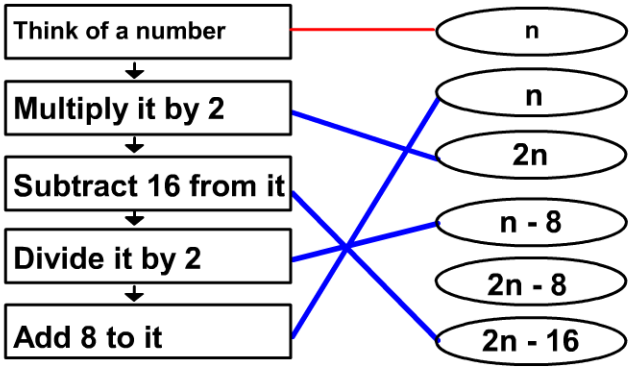

Q6

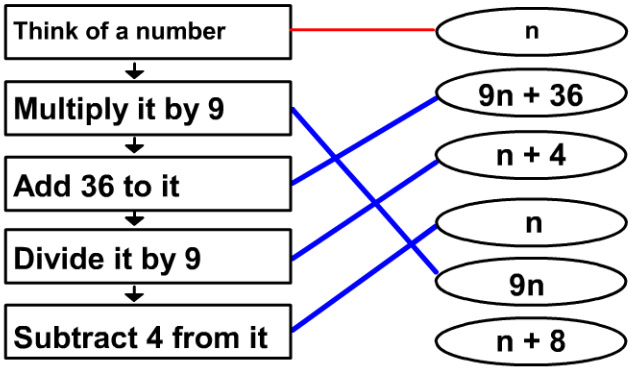